takshila learning
educate yourself

Class 1 (Shapes and Spaces) Worksheet

Inside and Outside

You are sitting inside your house. You play outside the house.

Q1. Tick (✓) the box in which objects are outside. Cross (X) the box in which objects are inside.

(i) 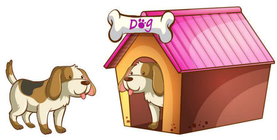

(ii) 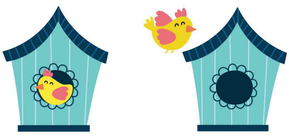

(iii) 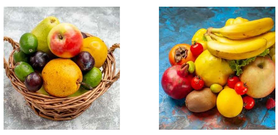

(iv) 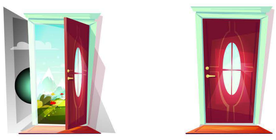

Bigger and Smaller

You are bigger than an ant. You are smaller than your mother.

Q2. Tick (✓) the box in which objects are bigger. Cross (X) the box in which objects are smaller.

(i) 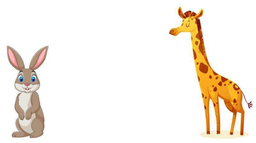

(ii) 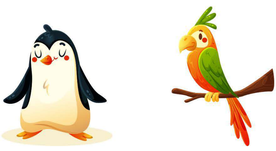

(iii) 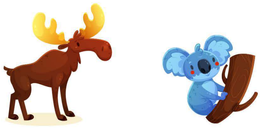

(iv) 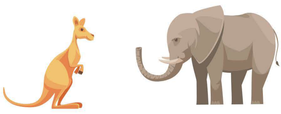

Biggest and smallest

Father is the biggest in the family. You are the smallest in the family.

Q3. Colour the biggest with red colour. Colour the smallest with green colour.

(i) 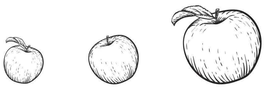

(ii) 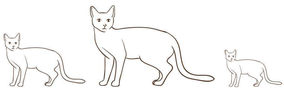

(iii) 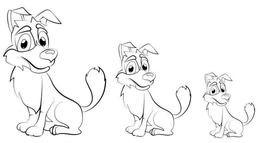

(iv) 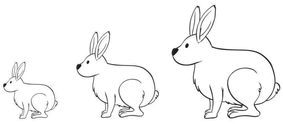

On and Under

Your notebook is on the table. Your legs are under the table.

Q4.

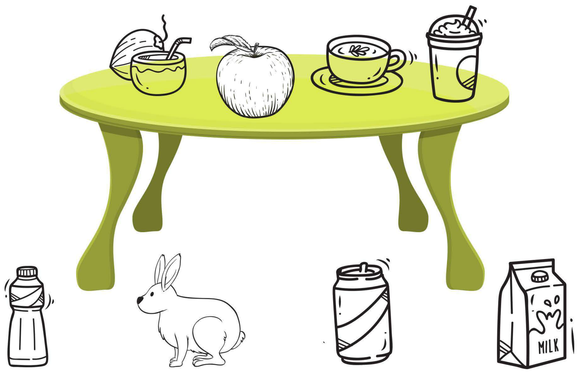

Colour the objects which are on the table with red. Colour the objects which are under the table in green colour.